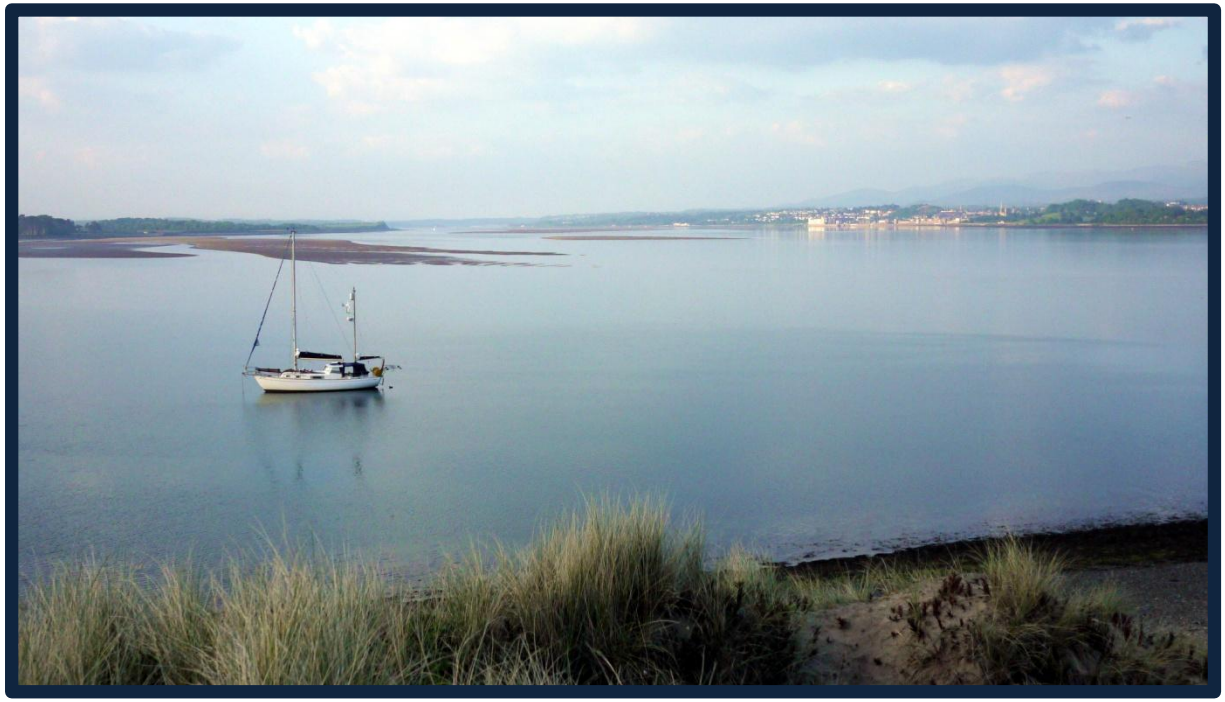

TIDAL TIMES & HEIGHTS

Working out tidal times and heights for Secondary Ports using tidal curves

Secondary Ports

A practical example of using a tidal curve to work out the times and heights of HW and LW at a secondary port

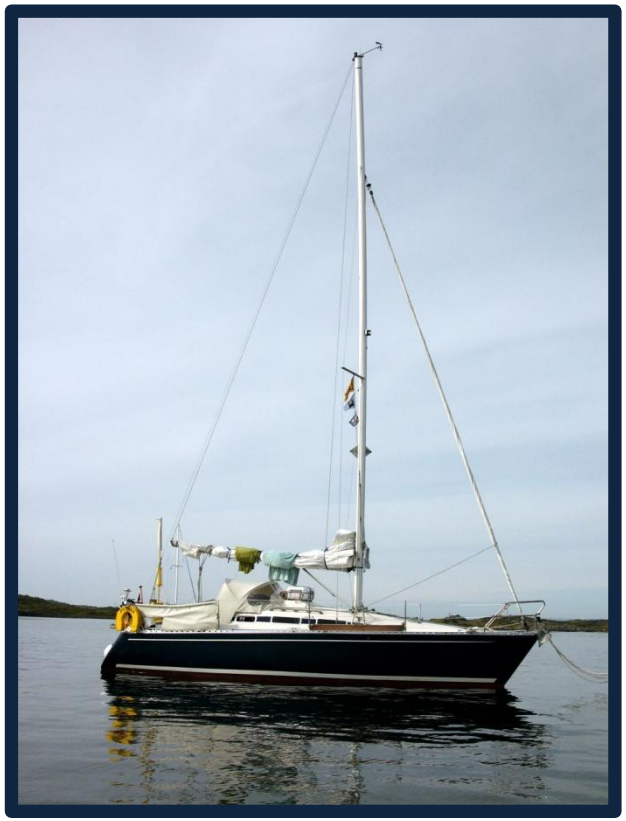

RYA

You Will Need

RYA Almanac

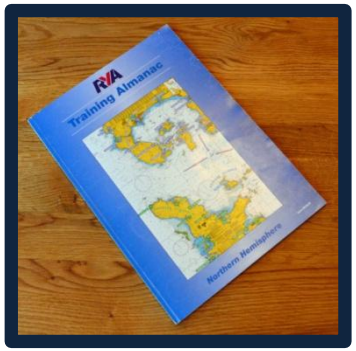

RYA Chartplotter

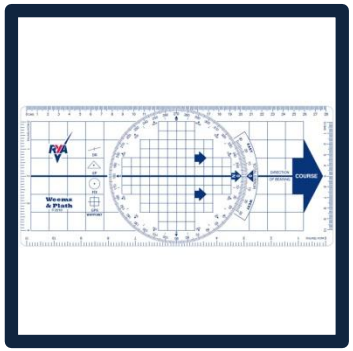

Pad of paper, pencil and rubber

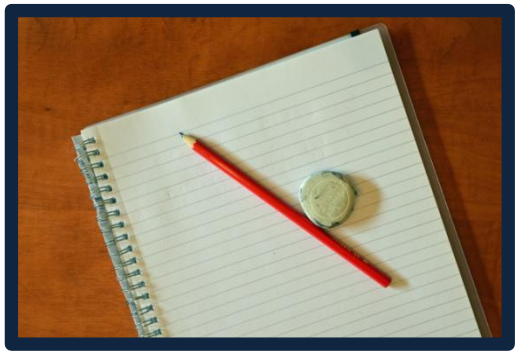

Question

- What is the time and height of HW at PORT FRASER in the early morning of 28th April and the height of the preceding LW?
- Work out the time and height of HW and the height of the preceding LW at ROZELLE COVE.
- What is the tidal height at ROZELLE COVE at 21.53 on the evening of 27th April?

RYA

Time of Tide

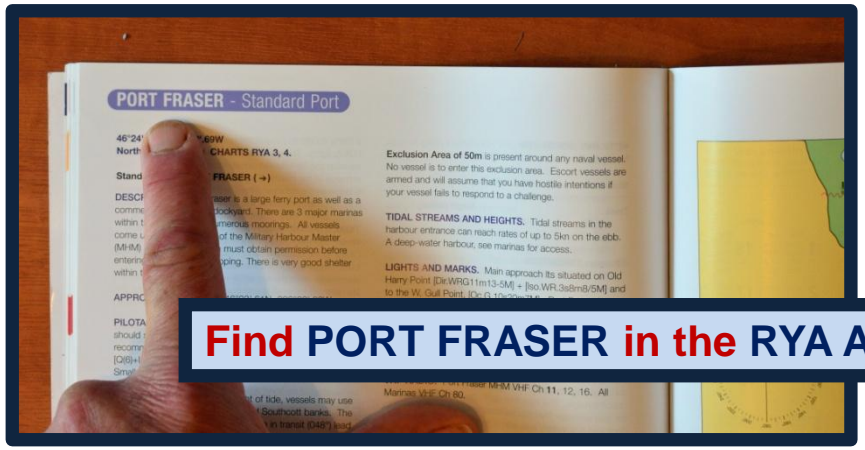

Find PORT FRASER in the RYA ALMANAC (from page 46)

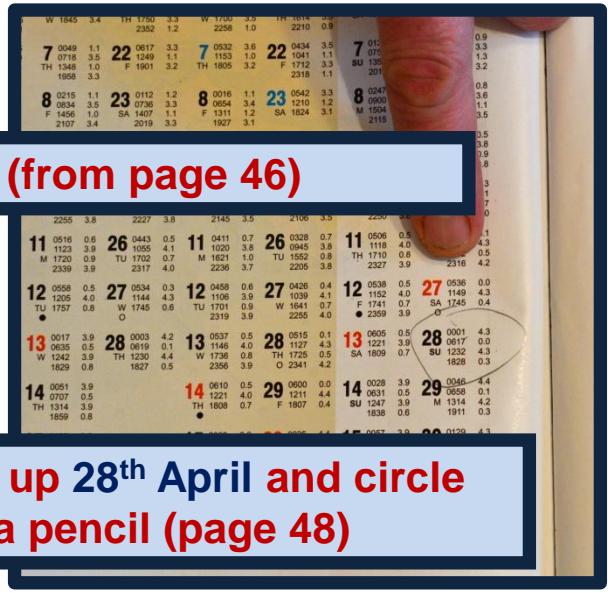

Look up 28th April and circle with a pencil (page 48)

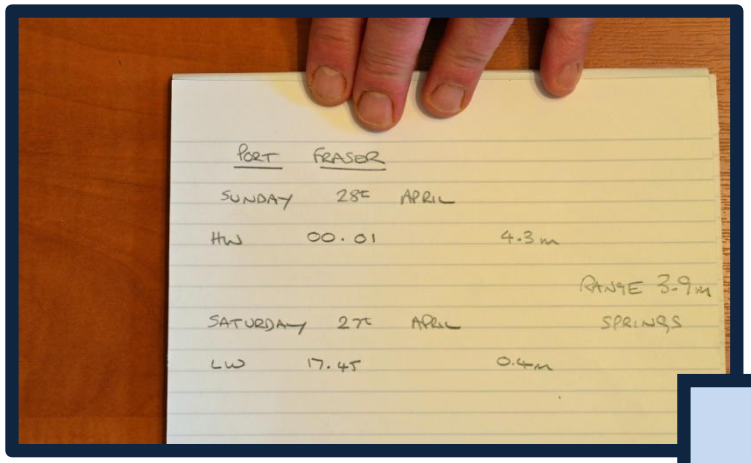

Write down the times of the tides required, their heights and whether they are springs or neaps

Time of Tide

Find ROZELLE COVE in the RYA ALMANAC (page 65)

46°17'.60N 005
Northern Territories CHARTS RYA 3, 4.

Standard Port PORT FRASER (←)

Times				Height (metres)			
High Water		Low Water		MHWS	MHWN	MLWN	MLWS
0000	0600	0500	1100	4.2	3.4	1.1	0.4
1200	1800	1700	2300				
Differences ROZELLE COVE							
-0038	-0018	-0036	-0014	+0.2	-0.2	+0.5	+0.2

DESCRIPTION. With a regular fast-ferry connection from Dunbarton (35min), Rozelle Cove Marina provides a less expensive alternative to mainland berthing. Excellent shelter within the marina (3m) and within the anchorages of the

marked channel; some rocky ledg
between piles. The unlit Y bns (X
may assist pilotage to the N of Pt
Reach should only be attempted
sufficient rise of tide. On the final
from the SW, before the final 180
& 2F.R (vert) marking the marina
confusing. Leave the 2F.R (vert)

TIDAL STREAMS AND
the Cove are generally weak ar
sideways drift may be experienc
funnels through the rocks and g

LIGHTS AND MARKS. To the
conspic tower (19m). The radio
marked with four (vert) R lights.

ROZWELL COVE
Differences to Port FRASER

0000	0600	MHWS	MHWN	MLWN	MLWS
1200	1800	4.2	3.4	1.1	0.4
-0038	-0018	+0.2	-0.2	+0.5	+0.2

Write down the differences in times and heights

You can see the correct time adjustment will be minus 38 minutes and 0.2m needs to be added the heights of both HW and LW

RYA

Time of Tide

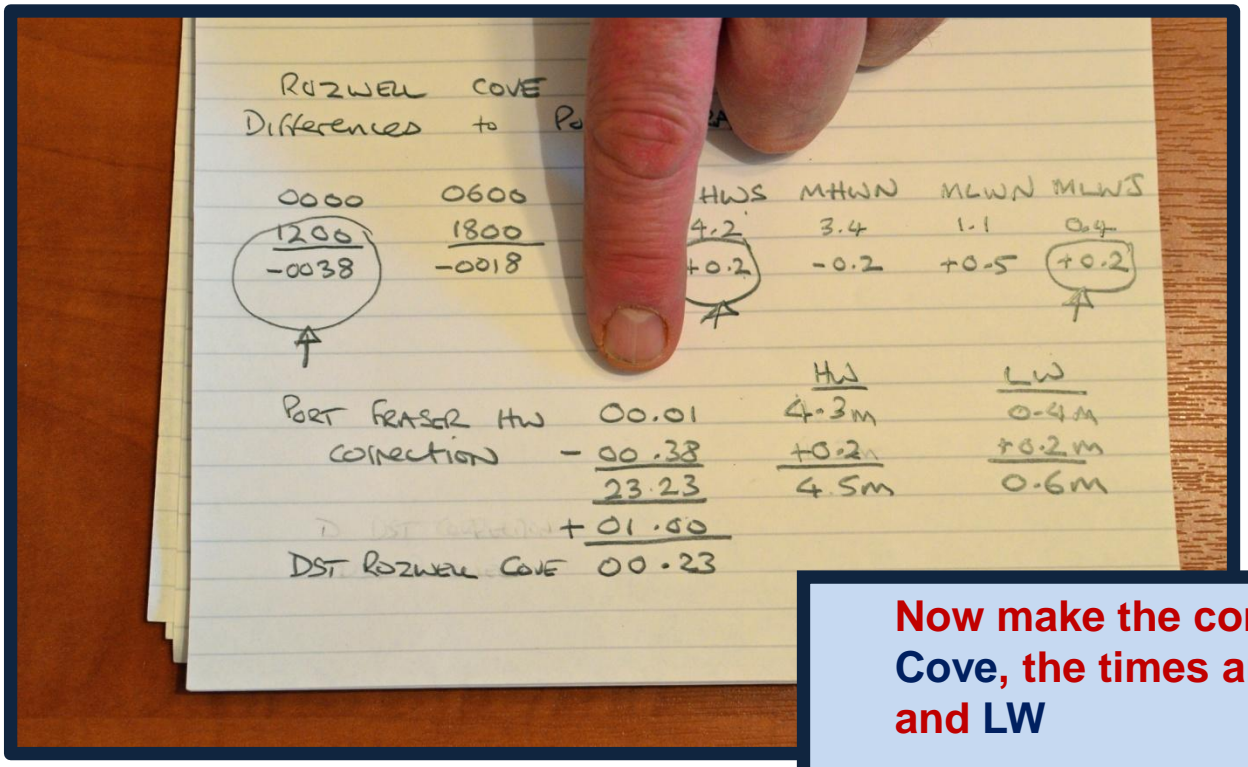

Now make the corrections for Rozelle Cove, the times and heights of HW and LW

Check to see if you need to make an adjustment for DST

In this example you do.....

Using the Tidal Curve

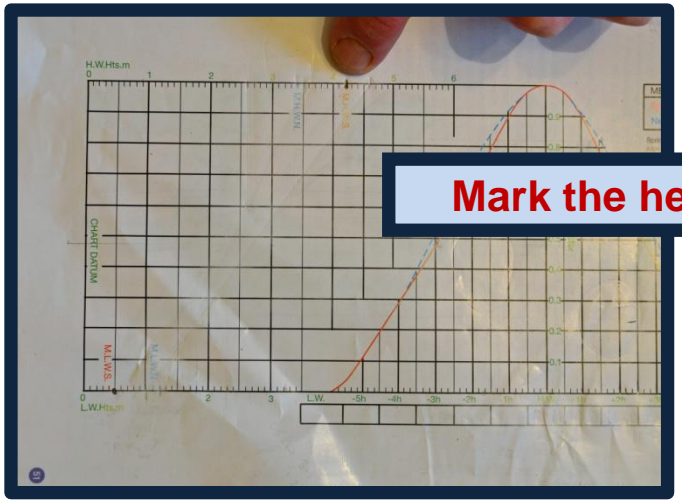

Now you can start to use the tidal curve. Firstly, find the tidal curve for PORT FRASER (page51)

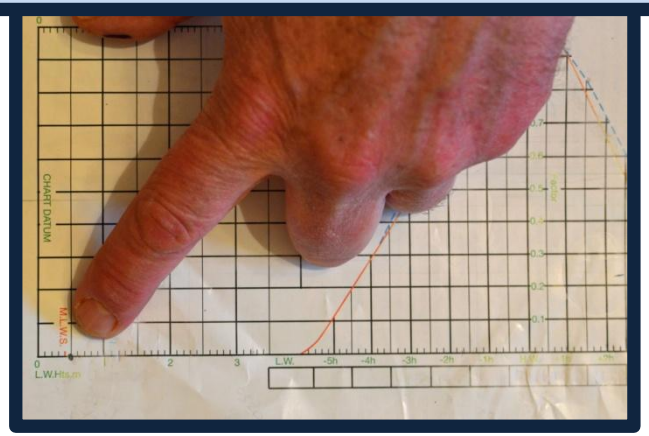

Mark the height of tide for that day at HW – 4.5m

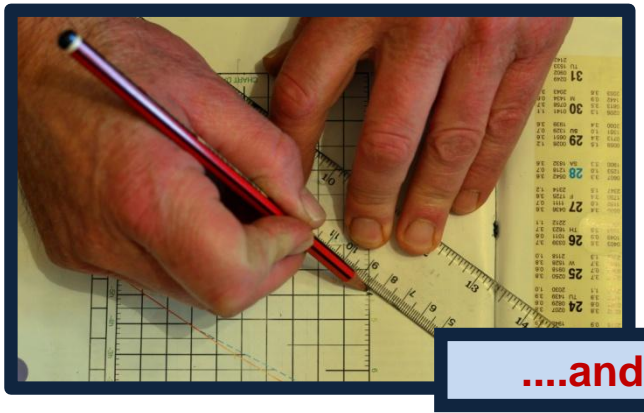

Mark the height of the previous LW – 0.6m

....and draw a line between the two

RYA

Using the Tidal Curve

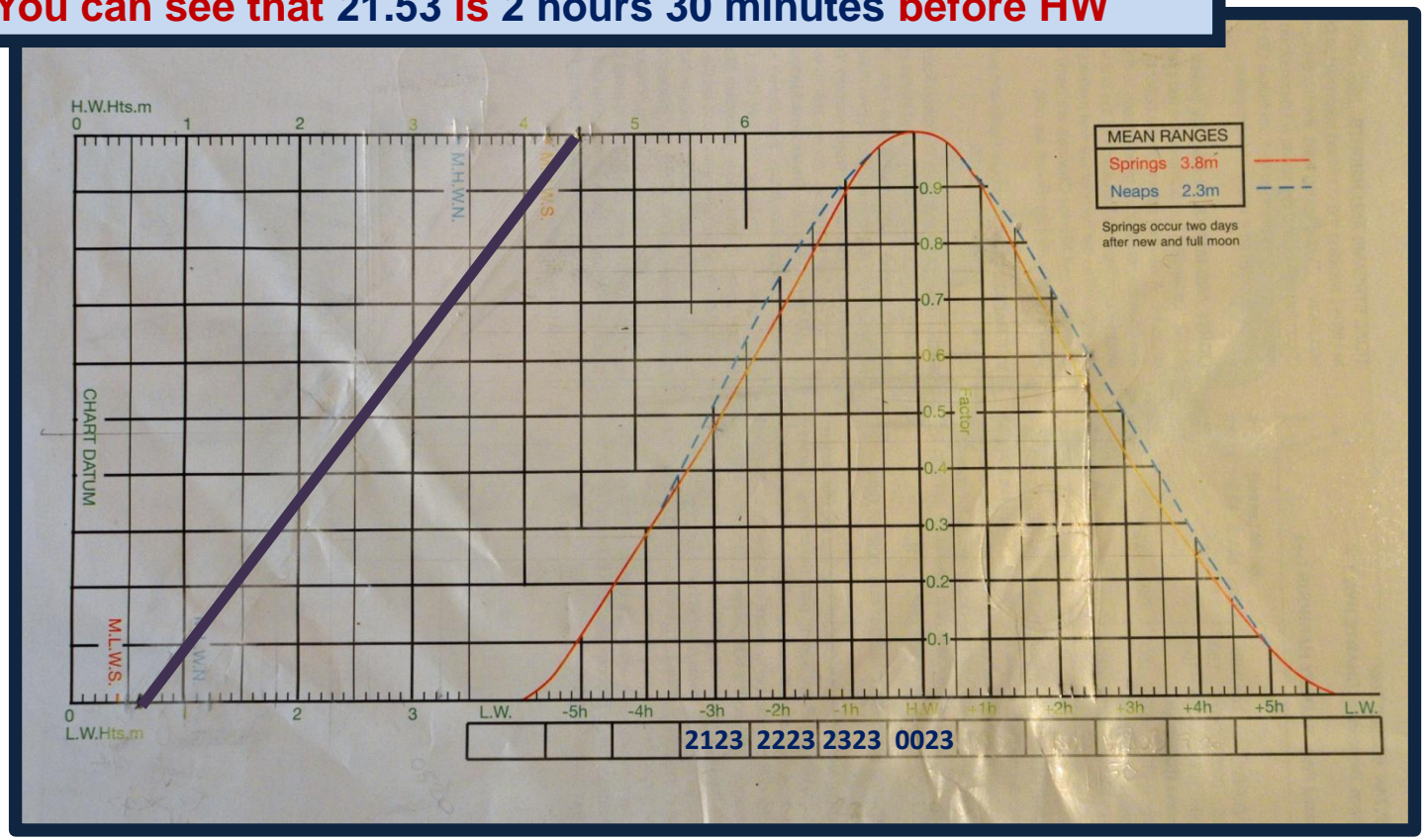

First add the time of HW and work it back to 21.53

You can see that 21.53 is 2 hours 30 minutes before HW

Using the Tidal Curve

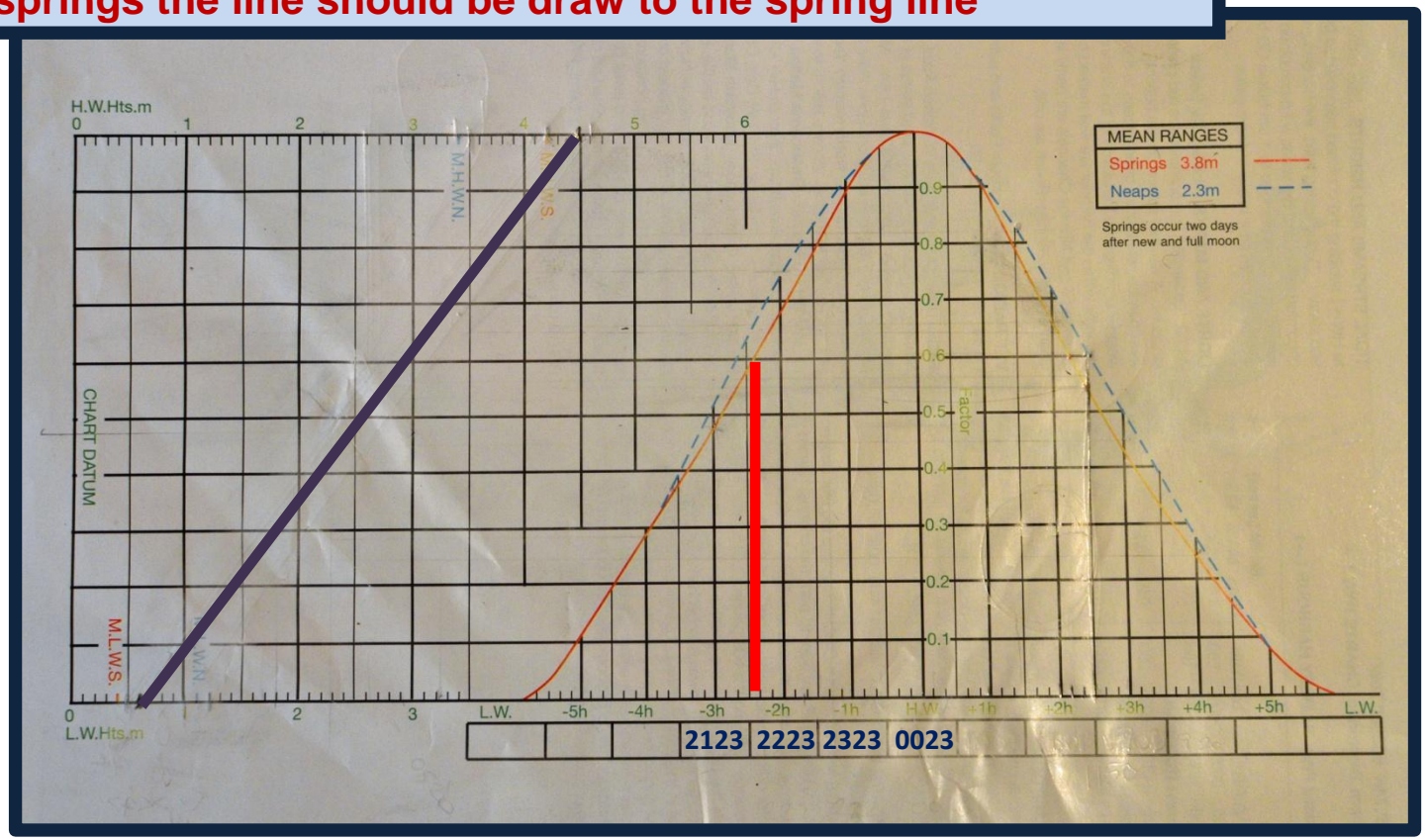

Now draw a line from the time to the tidal curve, as it is springs the line should be draw to the spring line

Using the Tidal Curve

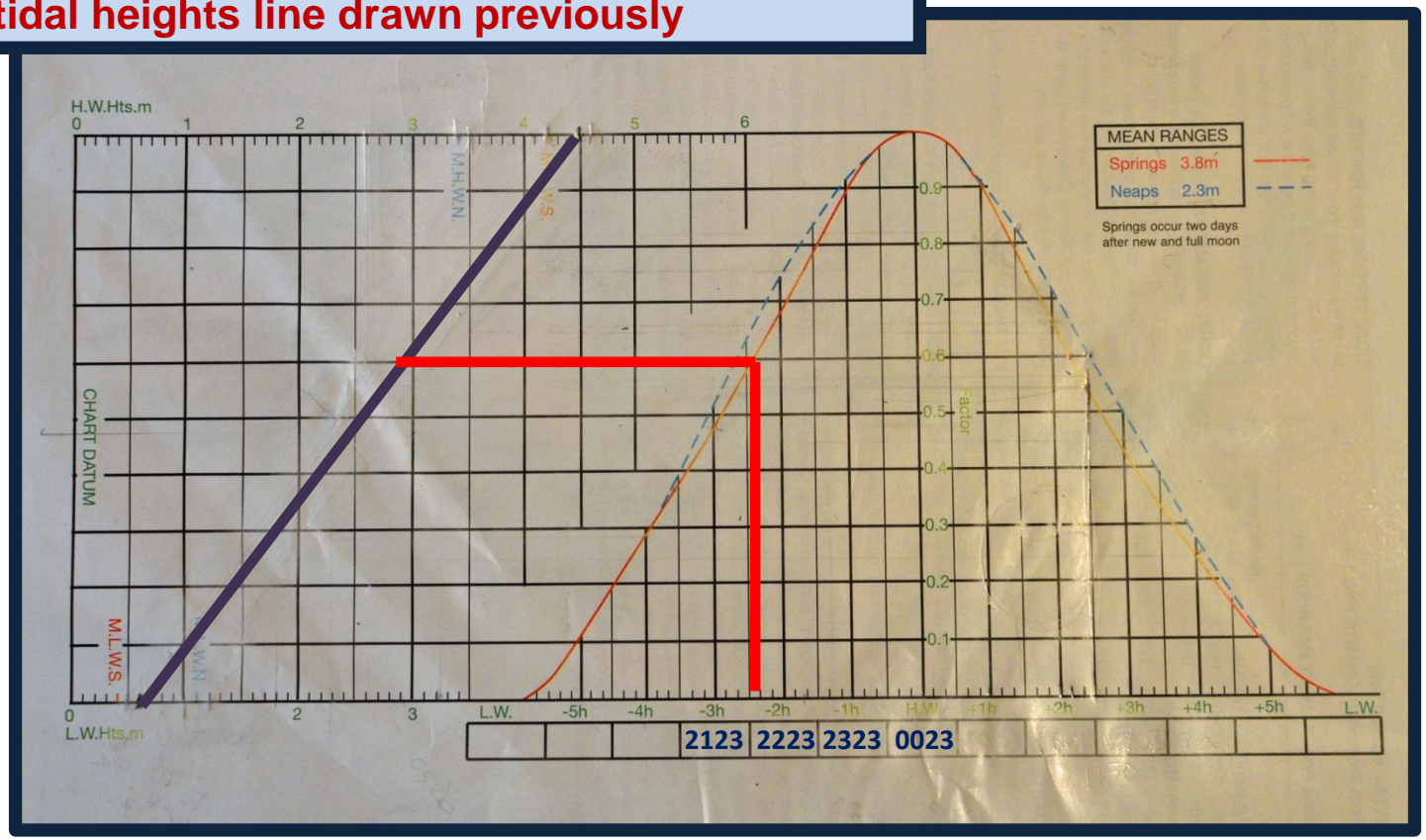

Then draw a line from the tidal curve to the tidal heights line drawn previously

Using the Tidal Curve

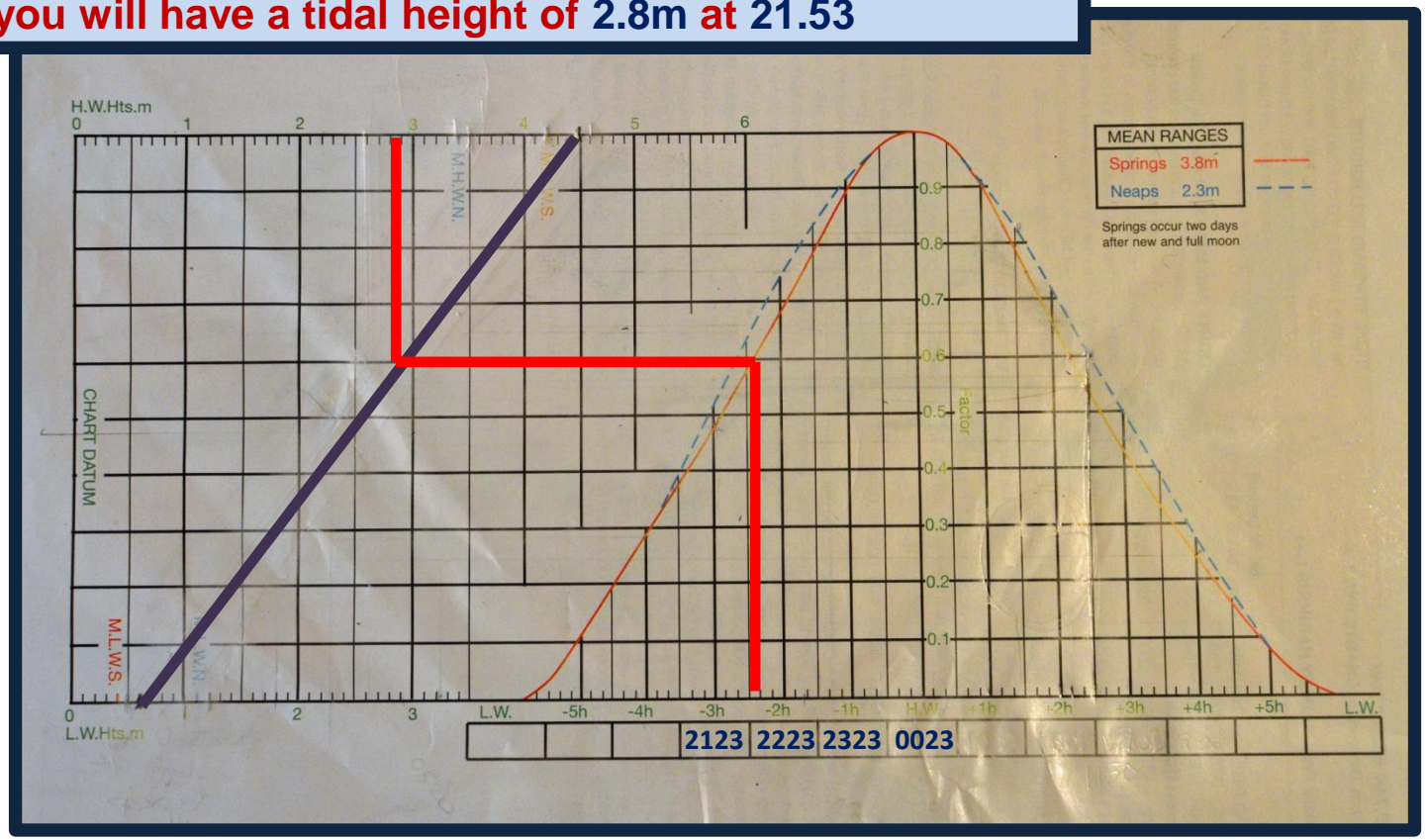

You can now draw the final line and you can see that you will have a tidal height of 2.8m at 21.53

Top Tips

TOP TIP

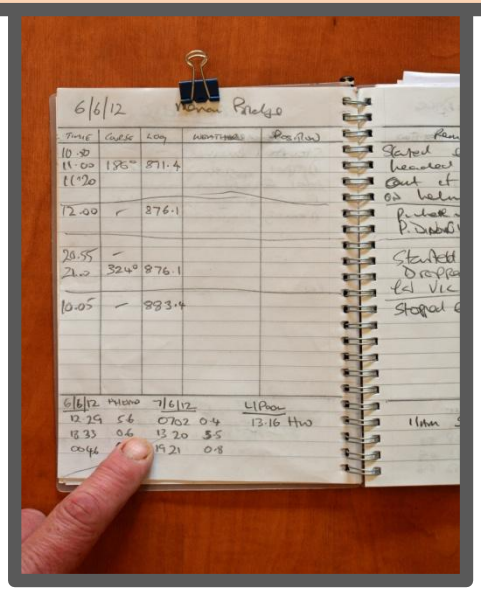

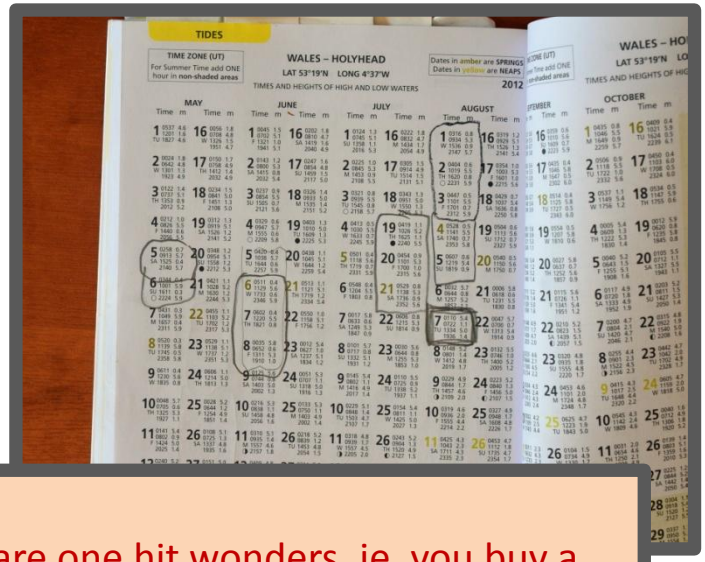

In the real world I write down my tidal information in my **LOGBOOK** on the page that I intend to use during the passage. That way I always have the information to hand when I need to refer to it.

TOP TIP

As almanacs are one hit wonders, ie, you buy a new one each year, I always circle the range of dates I am using. This is so I don't get confused and copy the wrong data and it makes checking much easier and quicker.

Top Tips

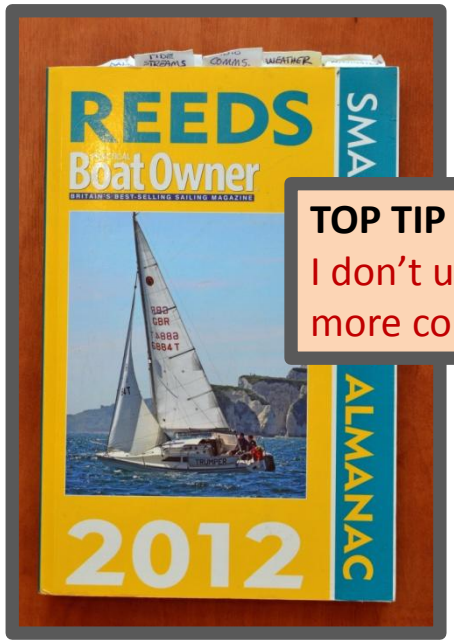

TOP TIP

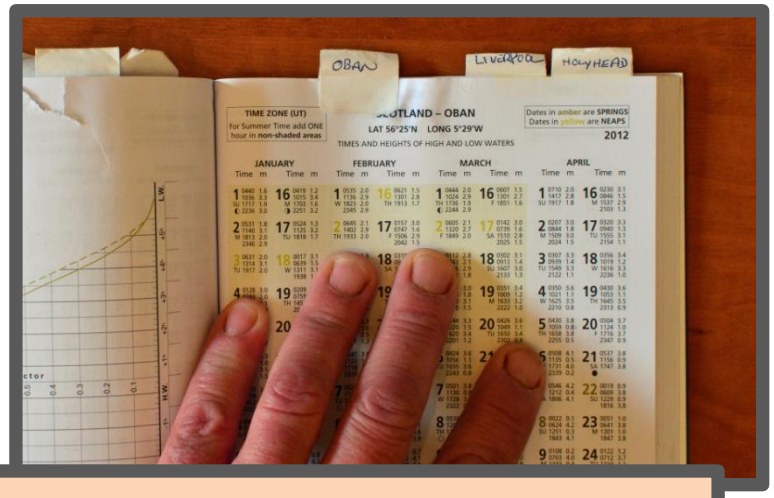

I don't use a full almanac and prefer the **PBO Cruising Almanac**.....it's more compact, better value for money and has all the information I need.

TOP TIP

Almanacs have load of pages of similar looking information. To make it easy to find tide times of ports I often use, I make tabs out of stickers. This way I can find the information I need quickly when I need to refer to it.

This website helps support us and our families.
If you found this document useful please consider donating £3.50 to the running of this website.

CLICK HERE TO DONATE £3.50

Thank you for your honesty.

Further Reading

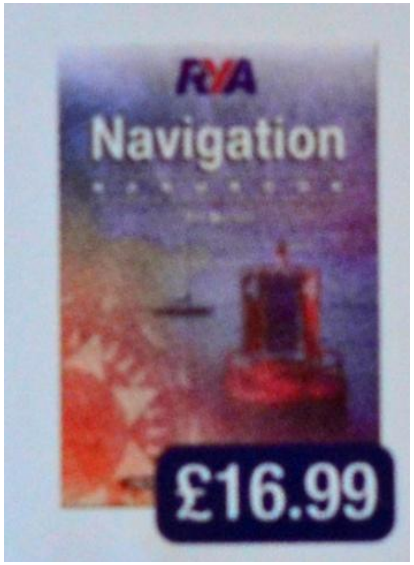

We highly recommend Tim Bartlett's
RYA Navigation Handbook (G6)

You can buy a copy of this book by visiting our on-line shop

www.penguinsailing.com